Mastering Number

Number sense Fluency

Will affect how well they do in maths in KS1, KS2 and KS3

Number Sense

Subitise	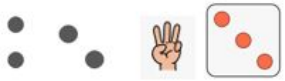
How many?	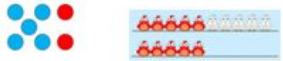
Put numbers in order	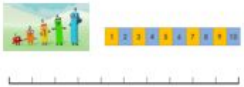
Numbers are made of other numbers	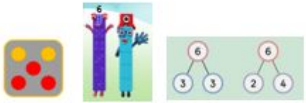
Compare	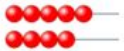 > < =
Facts and equations	3 + 2 = 5 2 + 3 = 5 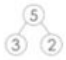 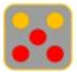

Focus on numbers to 10

and later to 20

Become mathematically observant.

Be able to describe and explain.

Models and representations

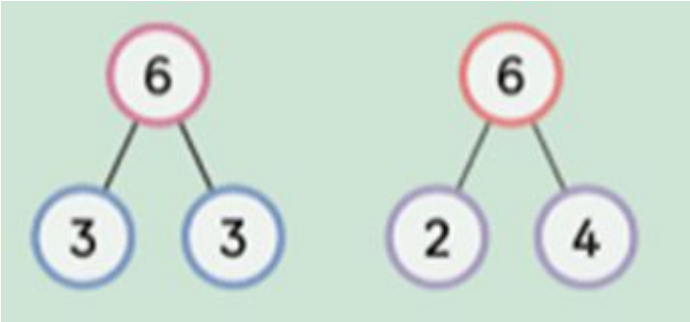

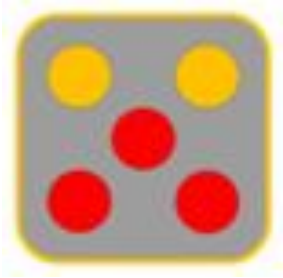

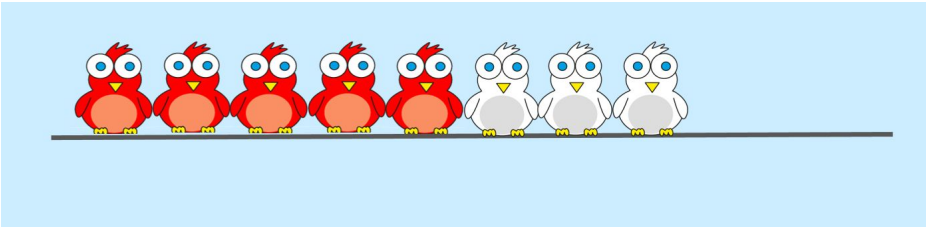

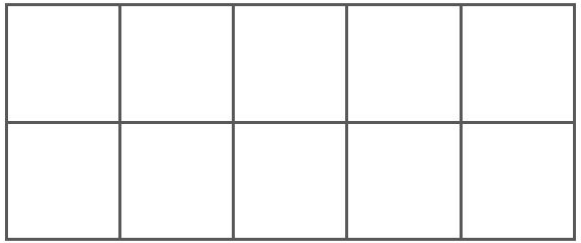

Doing, seeing, noticing, becomes a visual image.

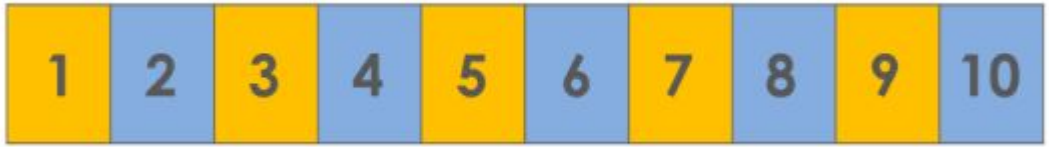
1
2
3
4
5
6
7
8
9
10

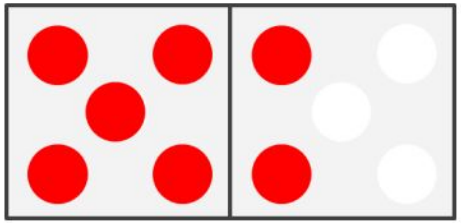

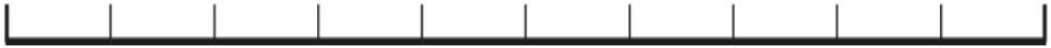

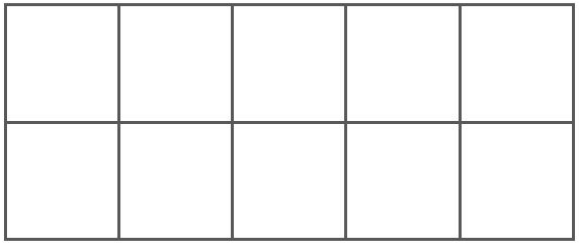

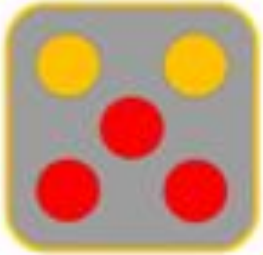

Space

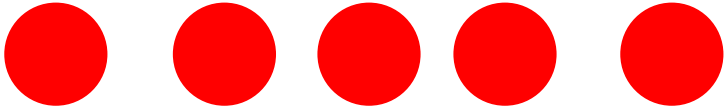

Space

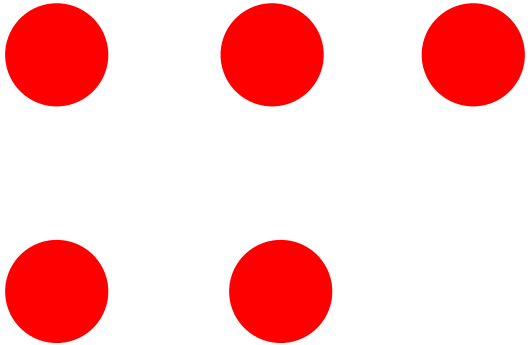

Space

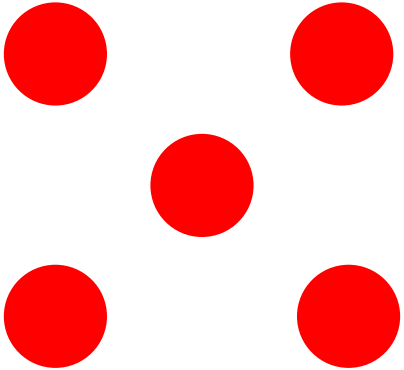

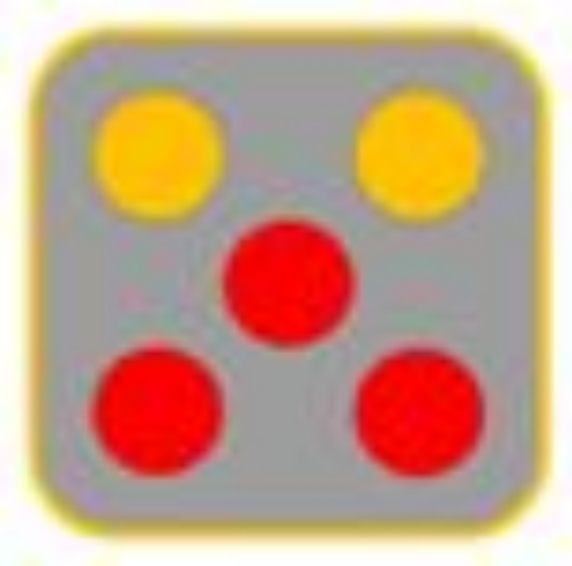

Slow down in order to go faster - resist speeding up

- Focused
- Time to embed

Won’t need to reteach - better progress in the long term

Number Blocks CBeebies

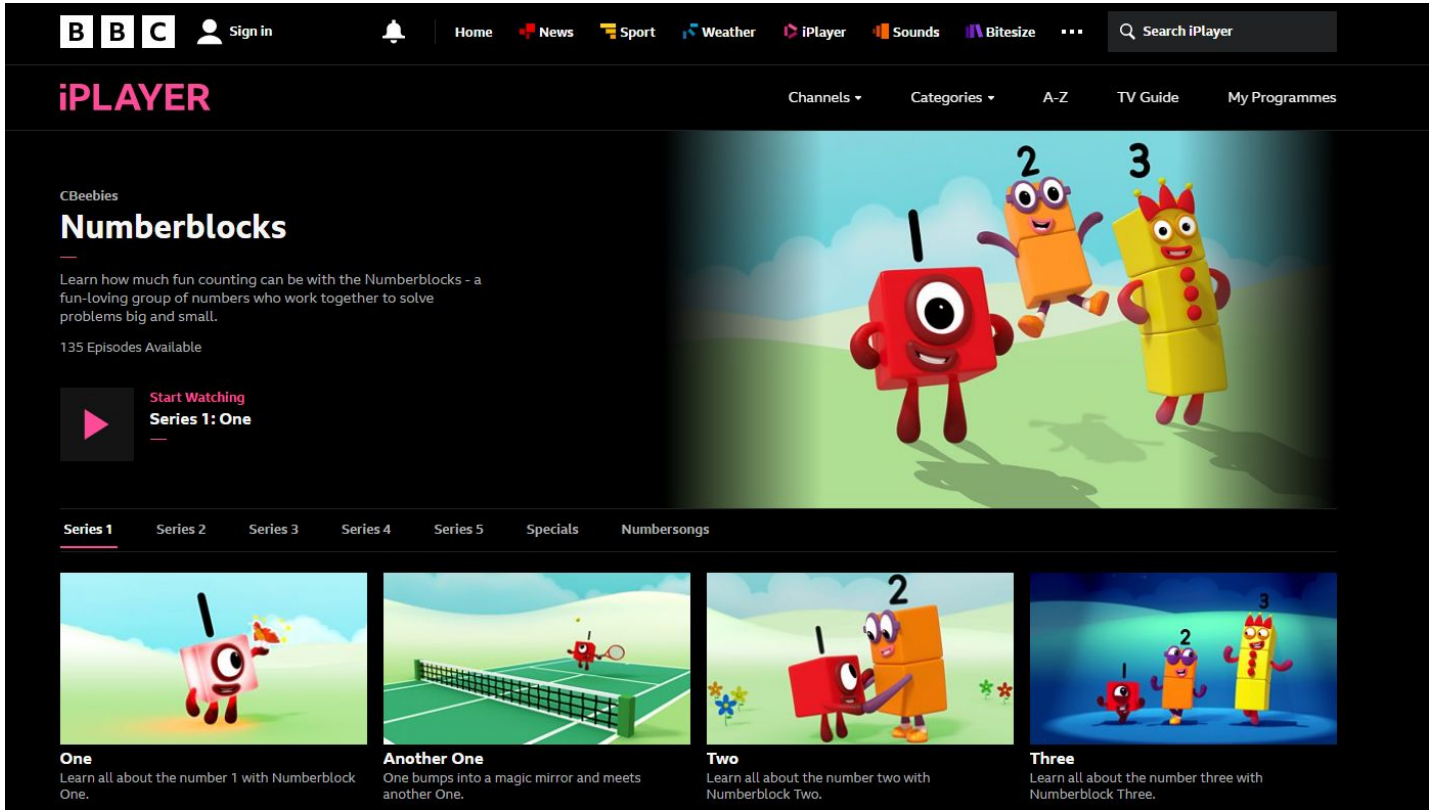

Don’t count

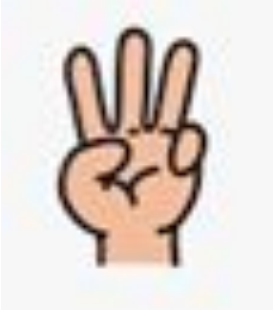

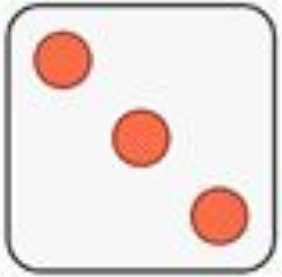

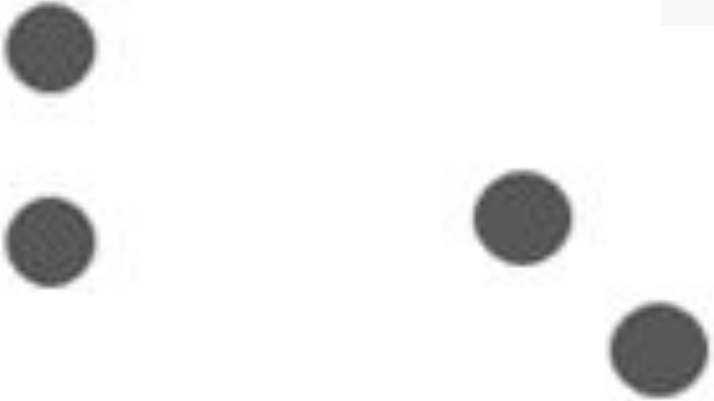

Subitise

Don’t count

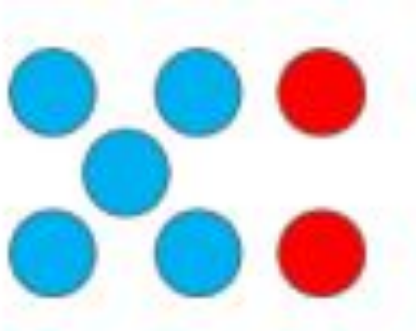

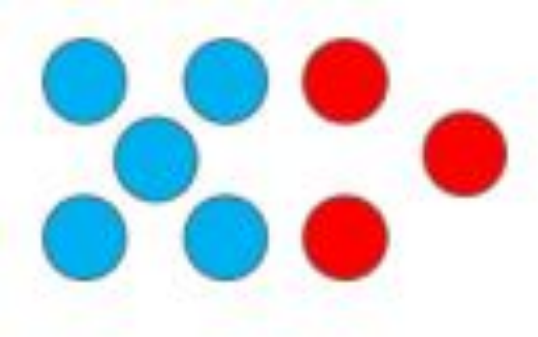

Subitise

Don’t count

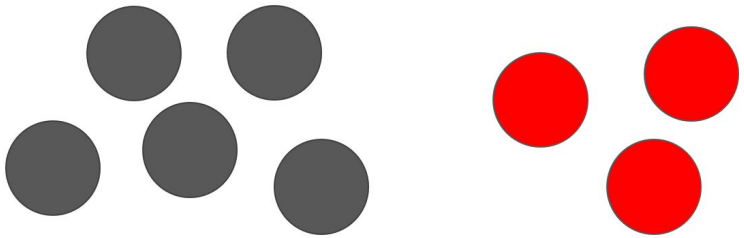

Subitise

Don’t count

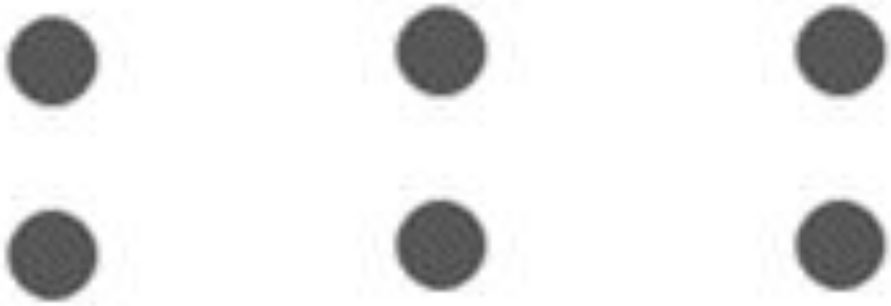

Subitise

Don’t count

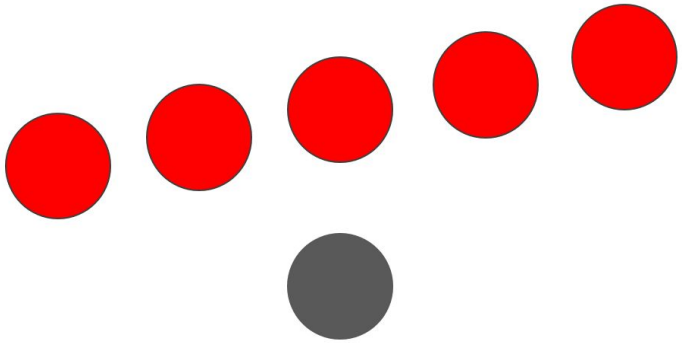

Subitise

Composition

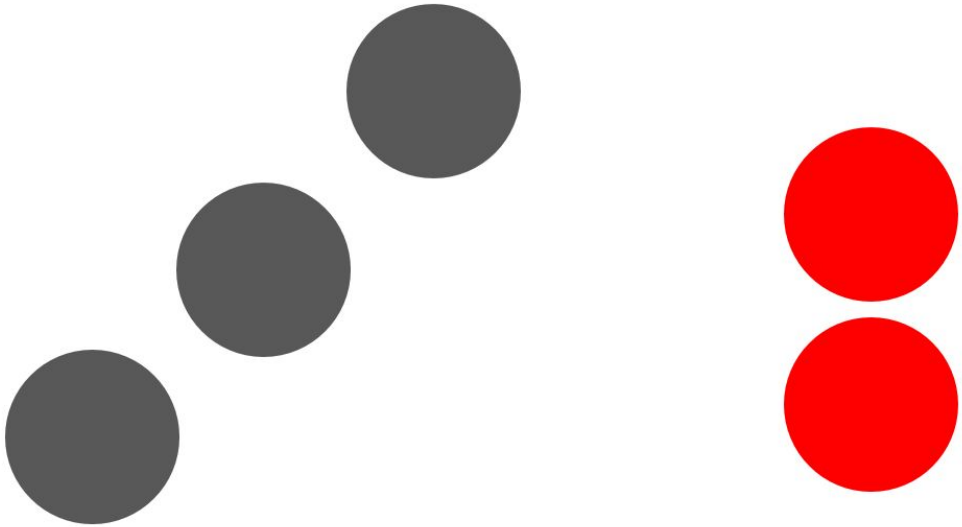

Composition

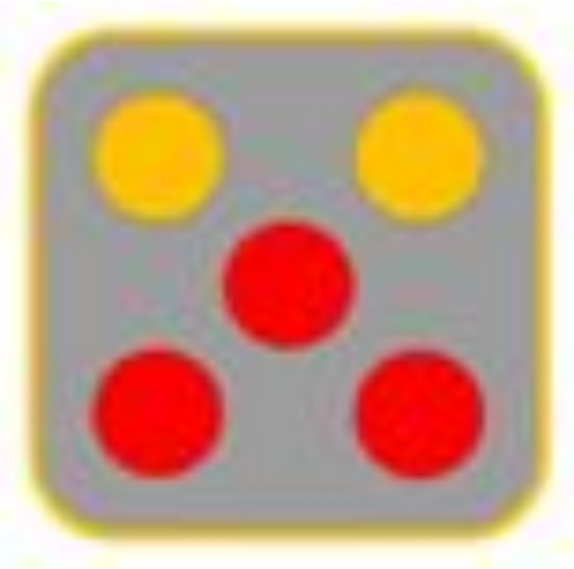

Composition

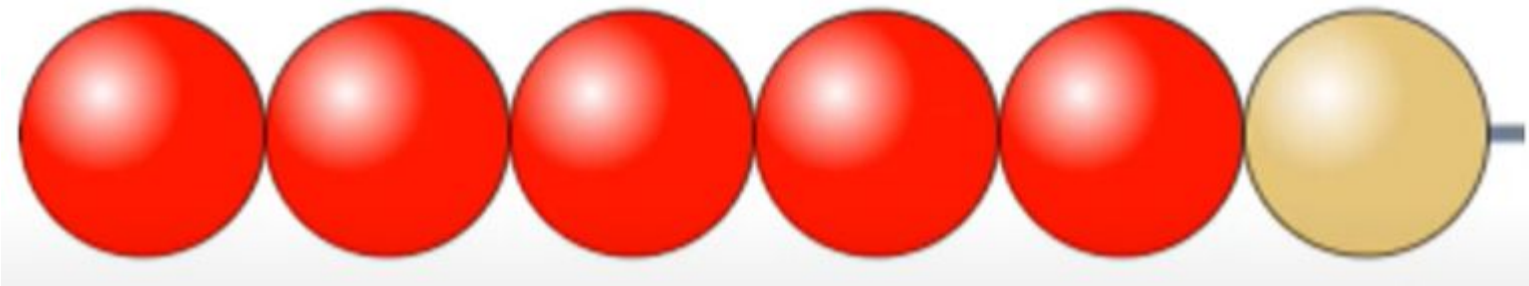

Composition

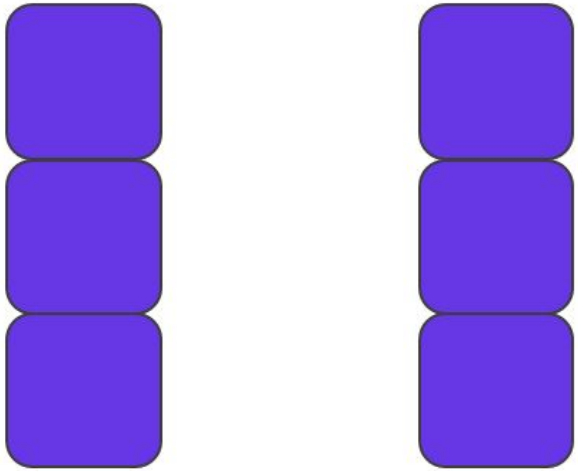

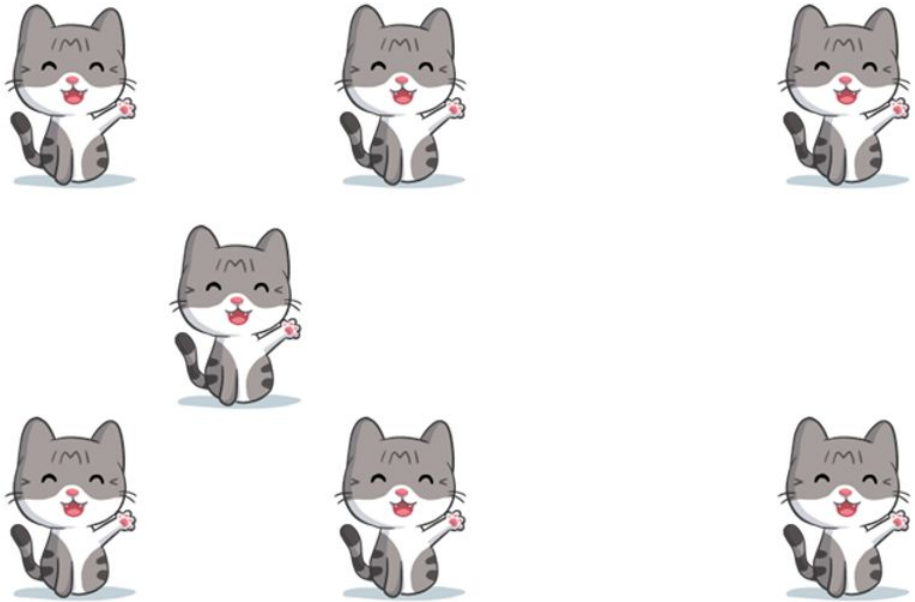

_____ is made of _____ and _____;
_____ and _____ make _____.

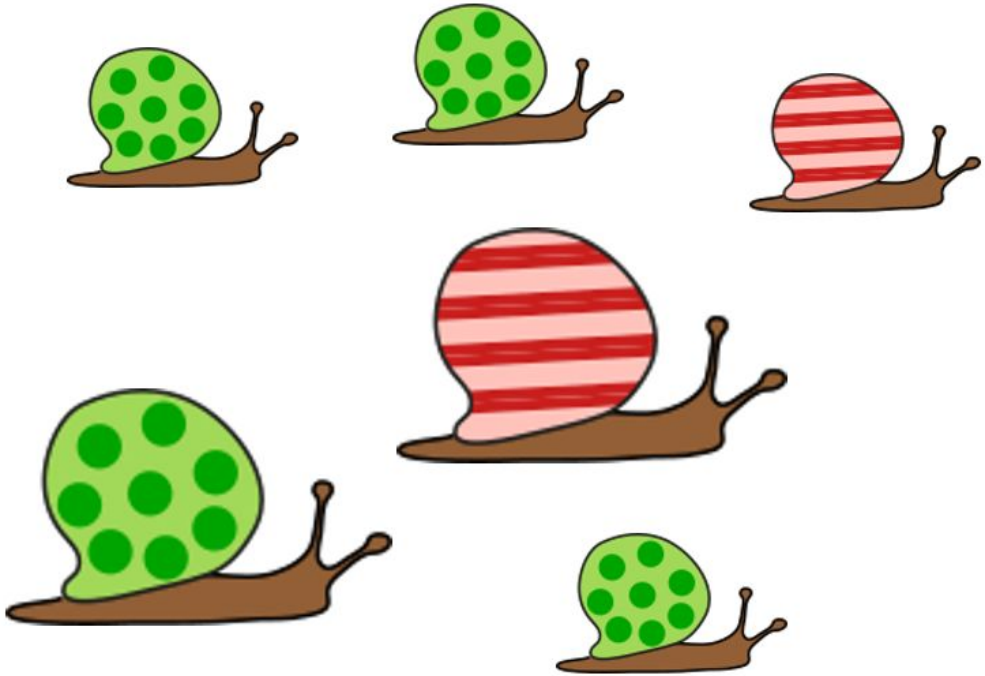

7

_____ is made of 5 and _____;
5 and _____ make _____.

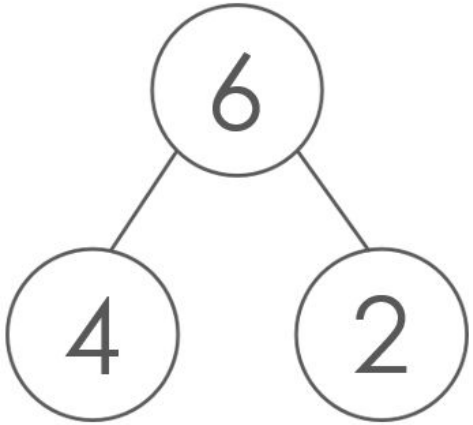
6
4
2

Ordering

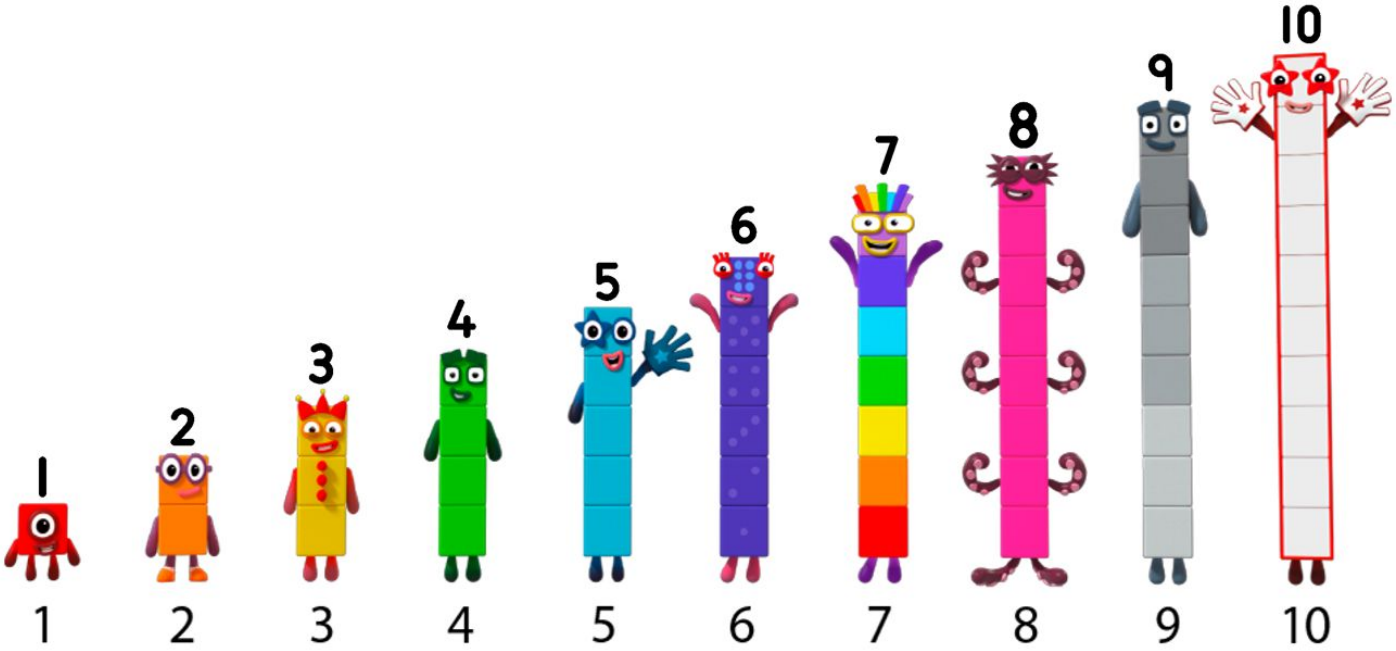

Why do the counting numbers make a staircase pattern?

Ordering

1	2	3	4	5	?	7	8	9	10
one	two	three	four	five		seven	eight	nine	ten

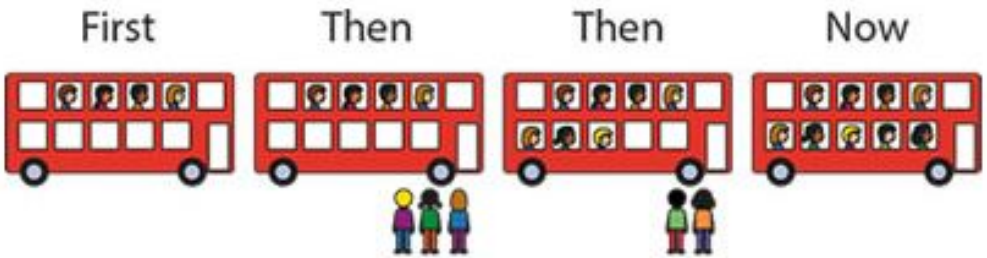
First
Then
Then
Now

Comparing

more than

fewer than

less than

not …….. and how you know

Understanding equations

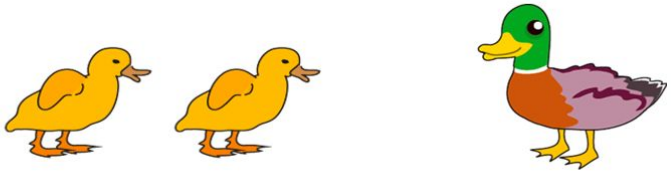

Write all the equations that match the picture

$2 + 1 = 3$

$1 + 2 = 3$

$3 = 2 + 1$

$3 = 1 + 2$

Understanding equations

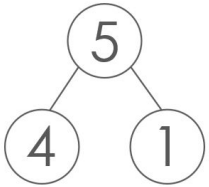

First, there were **5** buns.

Then, **some** buns were eaten.

Now, there is **1** bun.

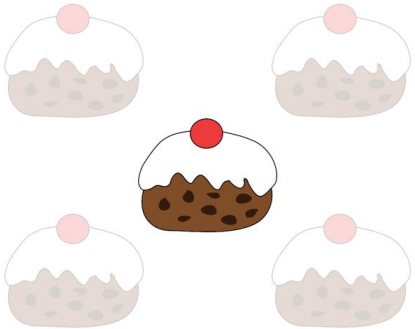

5 - 4 = 1

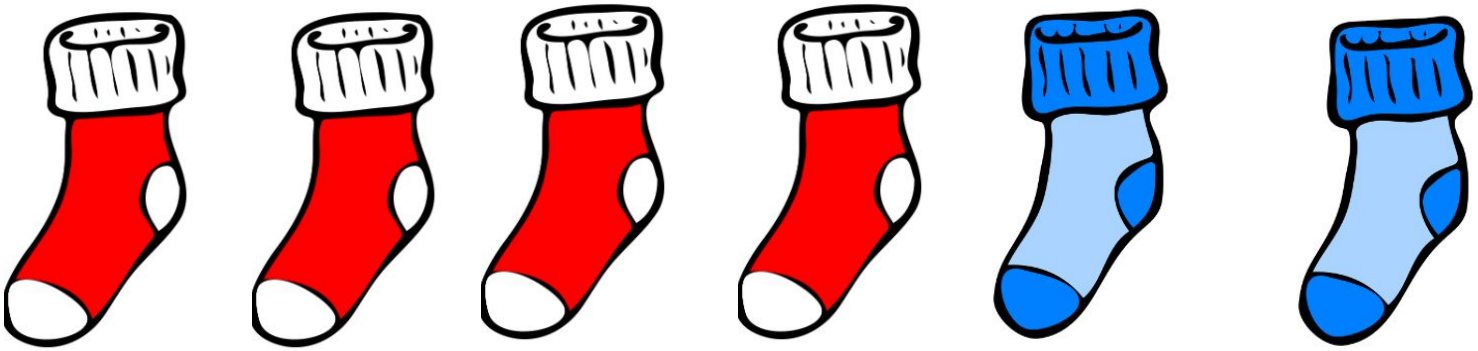

6 socks. 2 are blue. How many are not blue.

6 - 2 = 4

Numbers to 20

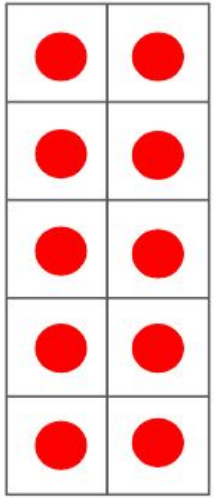

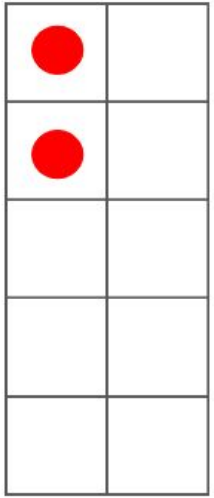

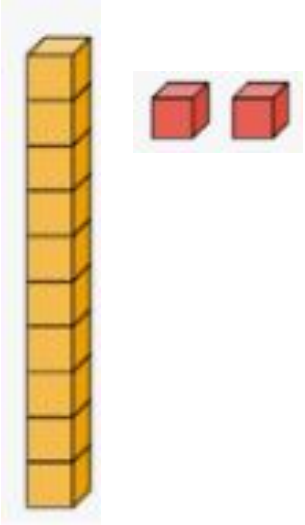

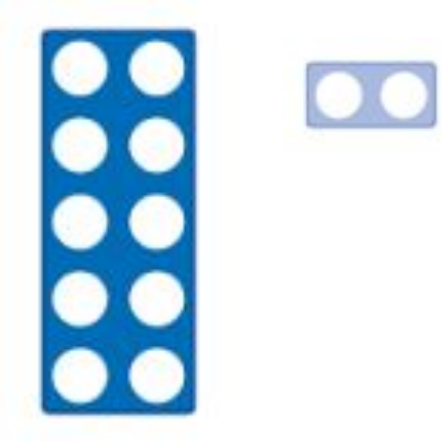

Numbers to 20

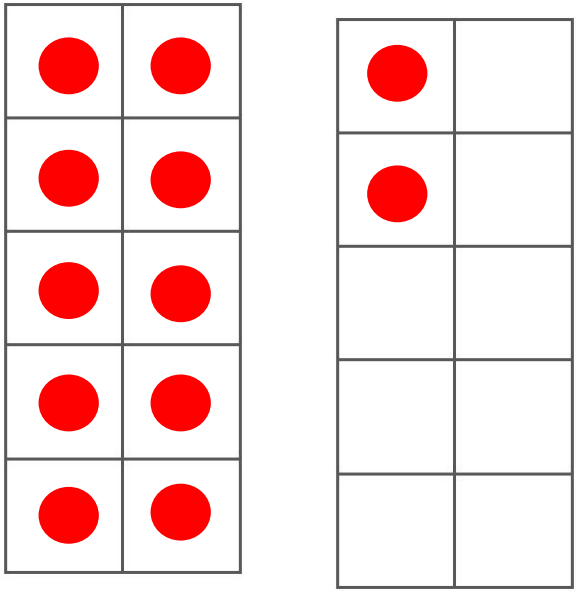

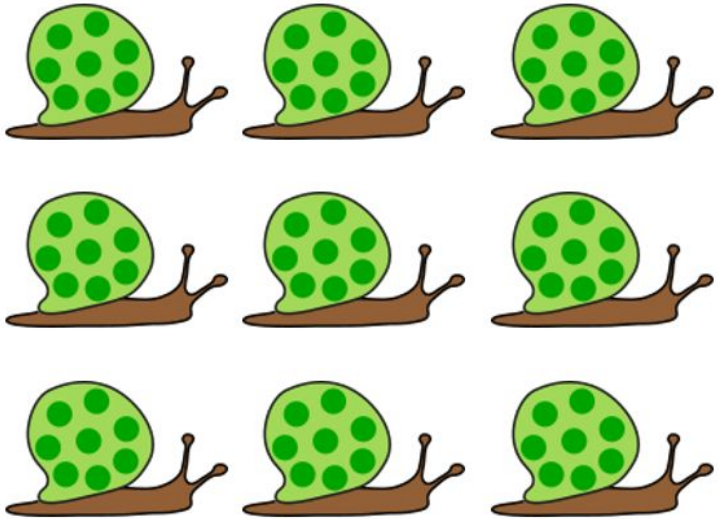

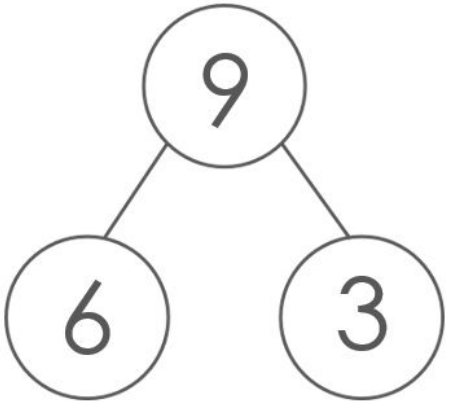

Can you tell a snail story using this diagram?